2024

AP® Music Theory

Sample Student Responses and Scoring Commentary

Inside:

Free-Response Question 1

- ☑ Scoring Guidelines
- ☑ Student Samples
- ☑ Scoring Commentary

© 2024 College Board. College Board, Advanced Placement, AP, AP Central, and the acorn logo are registered trademarks of College Board. Visit College Board on the web: collegeboard.org.

AP Central is the official online home for the AP Program: apcentral.collegeboard.org.

Question 1:

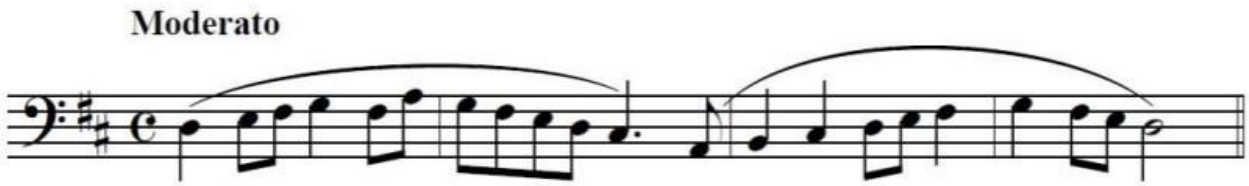

Melodic Dictation — 9 points

General Instructions

Use EITHER the regular scoring guide OR an alternate scoring guide, whichever gives the higher score.

I. Regular Scoring Guide

A. Award 1 point for each segment correct in **both** pitch and rhythm. — **1 point each (max 8)**

- A "segment" is any half measure of the original melody, even if occurring over a bar line or beginning on a metrically weak pulse.
- To receive credit, a segment must not overlap with any other segment receiving credit.
- Do not subdivide a note to identify a segment.
- To receive credit, a segment *may* be metrically shifted up to one segment before or after its original position.
- Give no credit for the final half note if notation of pitches continues thereafter.

B. If at least one segment is correct in pitch and rhythm, award 1 additional point to the total. For example, a response that is correct in all aspects receives a score of 8 + 1, or 9. Exception: Do not award a 9 unless all measures have the correct number of beats. Award an 8 (i.e., do not award the additional point) to an otherwise perfect response that does not use bar lines correctly. — **1 point**

C. Record any score of 4 or higher and move on to the next response.

D. If after applying I.A. and I.B. the score is less than 4, try an alternate scoring guide.

II. Alternate Scoring Guides (Do not award the additional point to the total.)

A. Award ½ point per segment of correct pitches. (Maximum of 4 points) — **½ point each (max 4)**

OR

B. Award ¼ point per segment of correct rhythm. (Maximum of 2 points) — **¼ point each (max 2)**

Rounding Fractional Scores

- Total scores of ½ and 1½ round up to the closest integer. Total scores of 2½ and 3½ round down to the closest integer.
- ¼ and ¾ points should be rounded to the closest integer.

© 2024 College Board

III. Scores with Additional Meaning

1 This score may also be used for a response that does not have one segment correct in both pitch and rhythm but has two or more redeeming qualities. (Do not award the additional point.) Redeeming qualities may include good contour, or multiple correct pitches or rhythms that do not comprise a complete segment.

0 This score is used for a response that demonstrates an attempt to answer the question but has no redeeming qualities (or only one) or a response that is off-topic or irrelevant.

NR Reserved for blank responses.

IV. Scoring Notes

A. The following notations will *not* receive credit: enharmonic equivalents; octave transpositions; dots *before* the notehead; accidentals *after* the notehead.

B. If you use an alternate scoring guide, do not award the extra point to the total.

C. If you try both regular and alternate scoring guides, award the higher of the scores if there is a difference.

D. Scores from one guide may *not* be combined with those from another guide.

Total for question 1 (Regular Scoring Guide) 9 points

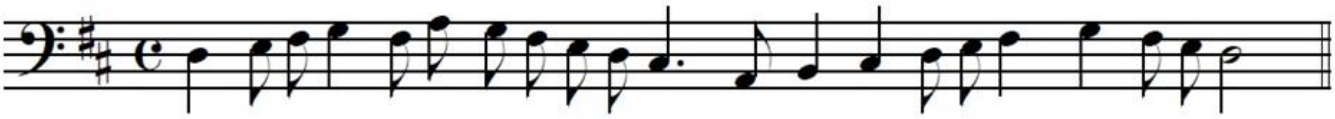

The melody is given below without bar lines and beams to assist in identifying segments (a segment is any half measure of the original melody, i.e., any set of two contiguous quarter-note beats):

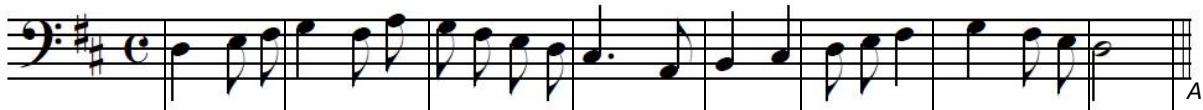

Record points for correct segments in the boxes below. Use either the regular scoring guide <u>or</u> one of the alternate scoring guides.

Segment	*1*	*2*	*3*	*4*	*5*	*6*	*7*	*8*	*Add. Pt.*
Regular Scoring									
Alt. for Pitch ½ point									*Max 4*
Alt. for Rhythm ¼ point									*Max 2*

© 2024 College Board

Question 1

Write your response to QUESTION 1 on this page.

MUSIC THEORY

SECTION II

Part A

Time—Approximately 1 hour and 10 minutes

Directions: Answer questions 1-7 in the space provided. If you choose to use the facing pages of manuscript paper for scratch work, be sure to save time for writing your final answer in the staves provided directly below each question. If you need to rewrite your answer to any question, use the facing page of music manuscript paper and indicate on the page with the question that your answer is on the facing page.

Questions 1-2

For each of these questions, you are to notate on the staves provided the correct pitch and rhythm of a short melody that you will hear. Make sure that any accidentals you use are appropriate for the key signature provided. In each case, the pulse will be established before the first playing of the melody.

Question 1.

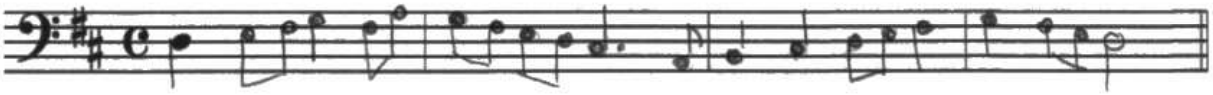

The melody will be played three times. There will be a pause of 30 seconds after the first playing and a one-minute pause after each subsequent playing. The melody you will hear uses all four of the measures provided below and contains no rests. The melody will be played on a tuba.

The pitch of the first note has been provided. Be sure to notate the rhythm of that note. Now listen to the melody for the first time and begin working.

Moderato

The melody for **Question 1** will now be played a second time.

The melody for **Question 1** will now be played a final time.

Unauthorized copying or reuse of any part of this page is illegal.

Use a pencil only. Do NOT write your name. Do NOT write outside the box.

Question 1

Write your response to QUESTION 1 on this page.

MUSIC THEORY

SECTION II

Part A

Time—Approximately 1 hour and 10 minutes

Directions: Answer questions 1-7 in the space provided. If you choose to use the facing pages of manuscript paper for scratch work, be sure to save time for writing your final answer in the staves provided directly below each question. If you need to rewrite your answer to any question, use the facing page of music manuscript paper and indicate on the page with the question that your answer is on the facing page.

Questions 1-2

For each of these questions, you are to notate on the staves provided the correct pitch and rhythm of a short melody that you will hear. Make sure that any accidentals you use are appropriate for the key signature provided. In each case, the pulse will be established before the first playing of the melody.

Question 1.

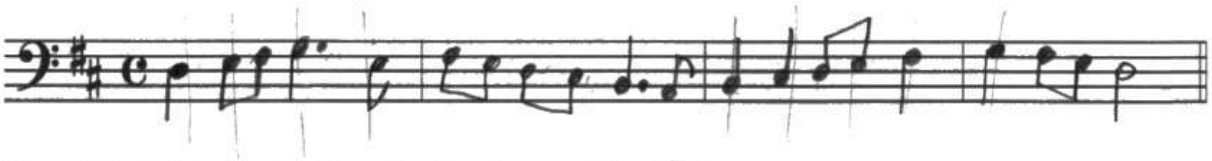

The melody will be played three times. There will be a pause of 30 seconds after the first playing and a one-minute pause after each subsequent playing. The melody you will hear uses all four of the measures provided below and contains no rests. The melody will be played on a tuba.

The pitch of the first note has been provided. Be sure to notate the rhythm of that note. Now listen to the melody for the first time and begin working.

Moderato

The melody for **Question 1** will now be played a second time.

The melody for **Question 1** will now be played a final time.

Unauthorized copying or reuse of any part of this page is illegal.

Use a pencil only. Do NOT write your name. Do NOT write outside the box.

Question 1

Write your response to QUESTION 1 on this page.

MUSIC THEORY

SECTION II

Part A

Time—Approximately 1 hour and 10 minutes

Directions: Answer questions 1-7 in the space provided. If you choose to use the facing pages of manuscript paper for scratch work, be sure to save time for writing your final answer in the staves provided directly below each question. If you need to rewrite your answer to any question, use the facing page of music manuscript paper and indicate on the page with the question that your answer is on the facing page.

Questions 1-2

For each of these questions, you are to notate on the staves provided the correct pitch and rhythm of a short melody that you will hear. Make sure that any accidentals you use are appropriate for the key signature provided. In each case, the pulse will be established before the first playing of the melody.

Question 1.

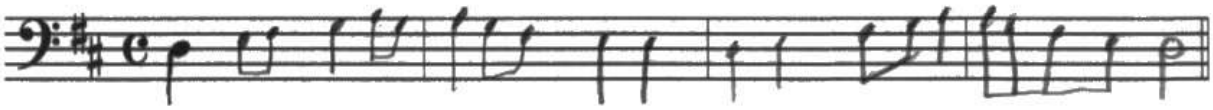

The melody will be played three times. There will be a pause of 30 seconds after the first playing and a one-minute pause after each subsequent playing. The melody you will hear uses all four of the measures provided below and contains no rests. The melody will be played on a tuba.

The pitch of the first note has been provided. Be sure to notate the rhythm of that note. Now listen to the melody for the first time and begin working. ♫

Moderato

The melody for **Question 1** will now be played a second time. ♫

The melody for **Question 1** will now be played a final time. ♫

Unauthorized copying or reuse of any part of this page is illegal.

Use a pencil only. Do NOT write your name. Do NOT write outside the box.

Question 1

Note: Student samples are quoted verbatim and may contain spelling and grammatical errors.

Overview

This question assessed students' ability to:

- convert an aural melody in bass clef, simple meter, and a major key to traditional music notation;
- notate rhythms in simple meter including beat and division patterns, and the dotted quarter-eighth rhythm;
- hear and notate a primarily stepwise melody, with leaps in the tonic and dominant triads; and
- hear and notate a melody with an octave range.

Sample: 1A
Score: 9

This represents an excellent response. All of the eight segments are correct in pitch and rhythm and 8 points were awarded. Following the Regular Scoring Guide, 1 point was added to the score of 8 for a total score of 9.

Sample: 1B
Score: 6

This represents a fair response. Five of the eight segments (one, five, six, seven, and eight) are correct in pitch and rhythm and were awarded 5 points. Segment two is incorrect in both pitch and rhythm, while segments three and four have the correct rhythm but are incorrect in pitch. Following the Regular Scoring Guide, 1 point was added to the score of 5 for a total score of 6.

Sample: 1C
Score: 3

This represents a poor response. Segments one and eight are correct in pitch and rhythm and 2 points were awarded. Segments two, five, and six have the correct rhythm but are incorrect in pitch. Segments three, four, and seven are incorrect in both pitch and rhythm. Following the Regular Scoring Guide, 1 point was added to the score of 2 for a total score of 3.

© 2024 College Board.
Visit College Board on the web: collegeboard.org.