AP® Biology

2024 Free-Response Questions

Updated Layout

Starting with the 2024 AP Biology Exam, your students will see a layout for the free-response questions (FRQs) that's different from prior exams. The new format will make the FRQs easier to read.

Here's what's changing:

• The stimulus material for the two long FRQs will be broken down into smaller segments.

• In some cases, the segments of stimulus material will remain at the top of the page, ahead of the questions that students must answer.

• In other cases, the segments of stimulus material will be embedded as part of the question that students must answer.

• The stimulus material for the four short FRQs will also follow this layout when the material is particularly long.

© 2024 College Board. College Board, Advanced Placement, AP, AP Central, and the acorn logo are registered trademarks of College Board. Visit College Board on the web: collegeboard.org.

AP Central is the official online home for the AP Program: apcentral.collegeboard.org.

2021

AP® CollegeBoard

AP® Biology
Free-Response Questions

Note: This document shows the updated layout for the free-response questions in Section II and is meant for example purposes only. The updated layout will appear on the 2024 exam.

© 2024 College Board. College Board, Advanced Placement, AP, AP Central, and the acorn logo are registered trademarks of College Board. Visit College Board on the web: collegeboard.org.

AP Central is the official online home for the AP Program: apcentral.collegeboard.org.

AP® BIOLOGY EQUATIONS AND FORMULAS

Statistical Analysis and Probability

Mean

$$\bar{x} = \frac{1}{n}\sum_{i=1}^{n} x_i$$

Standard Deviation

$$s = \sqrt{\frac{\sum (x_i - \bar{x})^2}{n-1}}$$

Standard Error of the Mean

$$SE_{\bar{x}} = \frac{s}{\sqrt{n}}$$

Chi-Square

$$\chi^2 = \sum \frac{(o-e)^2}{e}$$

Chi-Square Table

p value	Degrees of Freedom							
	1	2	3	4	5	6	7	8
0.05	3.84	5.99	7.81	9.49	11.07	12.59	14.07	15.51
0.01	6.63	9.21	11.34	13.28	15.09	16.81	18.48	20.09

$\bar{x}$ = sample mean

n = sample size

s = sample standard deviation (i.e., the sample-based estimate of the standard deviation of the population)

o = observed results

e = expected results

Σ = sum of all

Degrees of freedom are equal to the number of distinct possible outcomes minus one.

Laws of Probability

If A and B are mutually exclusive, then:

$$P(\text{A or B}) = P(\text{A}) + P(\text{B})$$

If A and B are independent, then:

$$P(\text{A and B}) = P(\text{A}) \times P(\text{B})$$

Hardy-Weinberg Equations

$p^2 + 2pq + q^2 = 1$

$p + q = 1$

p = frequency of allele 1 in a population

q = frequency of allele 2 in a population

Metric Prefixes

Factor	Prefix	Symbol
10^9	giga	G
10^6	mega	M
10^3	kilo	k
10^{-1}	deci	d
10^{-2}	centi	c
10^{-3}	milli	m
10^{-6}	micro	μ
10^{-9}	nano	n
10^{-12}	pico	p

Mode = value that occurs most frequently in a data set

Median = middle value that separates the greater and lesser halves of a data set

Mean = sum of all data points divided by number of data points

Range = value obtained by subtracting the smallest observation (sample minimum) from the greatest (sample maximum)

Rate and Growth

Rate

$$\frac{dY}{dt}$$

Population Growth

$$\frac{dN}{dt} = B - D$$

Exponential Growth

$$\frac{dN}{dt} = r_{max}N$$

Logistic Growth

$$\frac{dN}{dt} = r_{max}N\left(\frac{K-N}{K}\right)$$

dY = amount of change

dt = change in time

B = birth rate

D = death rate

N = population size

K = carrying capacity

r_{max} = maximum per capita growth rate of population

Simpson's Diversity Index

$$\text{Diversity Index} = 1 - \sum\left(\frac{n}{N}\right)^2$$

n = total number of organisms of a particular species

N = total number of organisms of all species

Water Potential (Ψ)

$$\Psi = \Psi_P + \Psi_S$$

Ψ_P = pressure potential

Ψ_S = solute potential

The water potential will be equal to the solute potential of a solution in an open container because the pressure potential of the solution in an open container is zero.

The Solute Potential of a Solution

$$\Psi_S = -iCRT$$

i = ionization constant (1.0 for sucrose because sucrose does not ionize in water)

C = molar concentration

R = pressure constant (R = 0.0831 liter bars/mole K)

T = temperature in Kelvin (°C + 273)

pH = $-\log[H^+]$

Surface Area and Volume

Surface Area of a Sphere

$$SA = 4\pi r^2$$

Surface Area of a Rectangular Solid

$$SA = 2lh + 2lw + 2wh$$

Surface Area of a Cylinder

$$SA = 2\pi rh + 2\pi r^2$$

Surface Area of a Cube

$$SA = 6s^2$$

Volume of a Sphere

$$V = \frac{4}{3}\pi r^3$$

Volume of a Rectangular Solid

$$V = lwh$$

Volume of a Cylinder

$$V = \pi r^2 h$$

Volume of a Cube

$$V = s^3$$

r = radius

l = length

h = height

w = width

s = length of one side of a cube

SA = surface area

V = volume

BIOLOGY

SECTION II

Time—1 hour and 30 minutes

6 Questions

Directions: Questions 1 and 2 are long free-response questions that require about 25 minutes each to answer. Questions 3 through 6 are short free-response questions that require about 10 minutes each to answer.

Read each question carefully and completely. Answers must be written out in paragraph form. Outlines, bulleted lists, or diagrams alone are not acceptable.

You may plan your answers in this orange booklet, but no credit will be given for anything written in this booklet. **You will only earn credit for what you write in the separate Free Response booklet.**

Question 1 is on the following page.

© 2024 College Board.
Visit College Board on the web: collegeboard.org.

GO ON TO THE NEXT PAGE.

1. Polycystic kidney disease (PKD) is an inherited disease that causes water loss from the body and affects cell division in the kidneys. Because water movement across cell membranes is related to ion movement, scientists investigated the role of the Na+/K+ATPase (also known as the sodium/potassium pump) in this disease. Ouabain, a steroid hormone, binds to the Na+/K+ATPase in plasma membranes.

(a)

(i) **Describe** the characteristics of the plasma membrane that prevent simple diffusion of Na^+ and K^+ across the membrane.

(ii) **Explain** why ATP is required for the activity of the Na^+ / K^+ATPase.

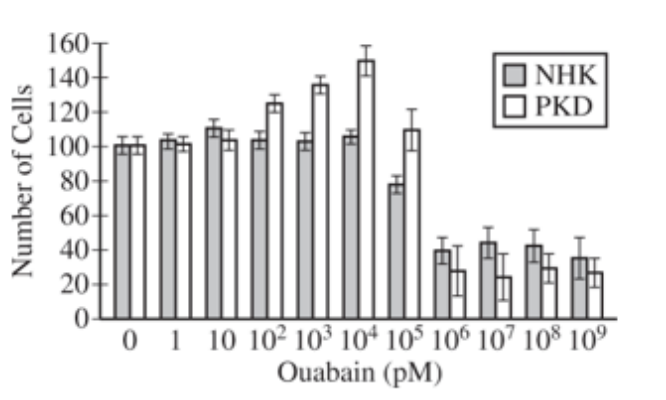

Individuals with PKD have a genetic mutation that results in an increased binding of ouabain to the Na+/K+ATPase. The scientists treated normal human kidney (NHK) cells and PKD cells with increasing concentrations of ouabain and measured the number of cells (Figure 1) and the activity of the Na+ / K+ATPase (Figure 2) after a period of time. The scientists hypothesized that a signal transduction pathway that includes the protein kinases MEK and ERK (Figure 3) may play a role in PKD symptoms.

Figure 1. Cell number compared with the number of cells at 0 pM ouabain. Normal human kidney (NHK) cells and polycystic kidney disease (PKD) cells were treated with increasing concentrations of ouabain. Error bars represent ±2SE.

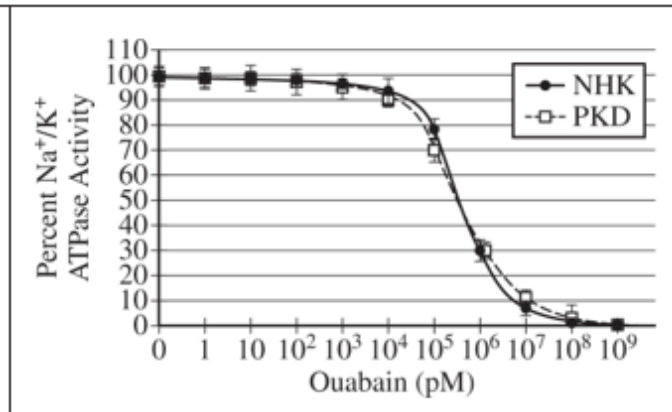

Figure 2. Percent Na^+/K^+ATPase activity of NHK and PKD cells treated with increasing concentrations of ouabain. Error bars represent ±2SE.

(b)

(i) **Identify** a dependent variable in the experiment represented in Figure 1.

(ii) **Justify** the use of normal human kidney (NHK) cells as a control in the experiments.

(iii) **Justify** the use of a range of ouabain concentrations in the experiment represented in Figure 1.

© 2024 College Board.
Visit College Board on the web: collegeboard.org.

GO ON TO THE NEXT PAGE.

(c)

(i) Based on the data shown in Figure 2, **describe** the relationship between the concentration of ouabain and the Na^+/K^+ ATPase activity both in normal human kidney (NHK) cells AND in PKD cells.

(ii) The scientists determined that Na^+/K^+ ATPase activity in PKD cells treated with 1 pM ouabain is 150 units of ATP hydrolyzed/sec. **Calculate** the expected Na^+/K^+ ATPase activity (units/sec) in PKD cells treated with 10^6 pM ouabain.

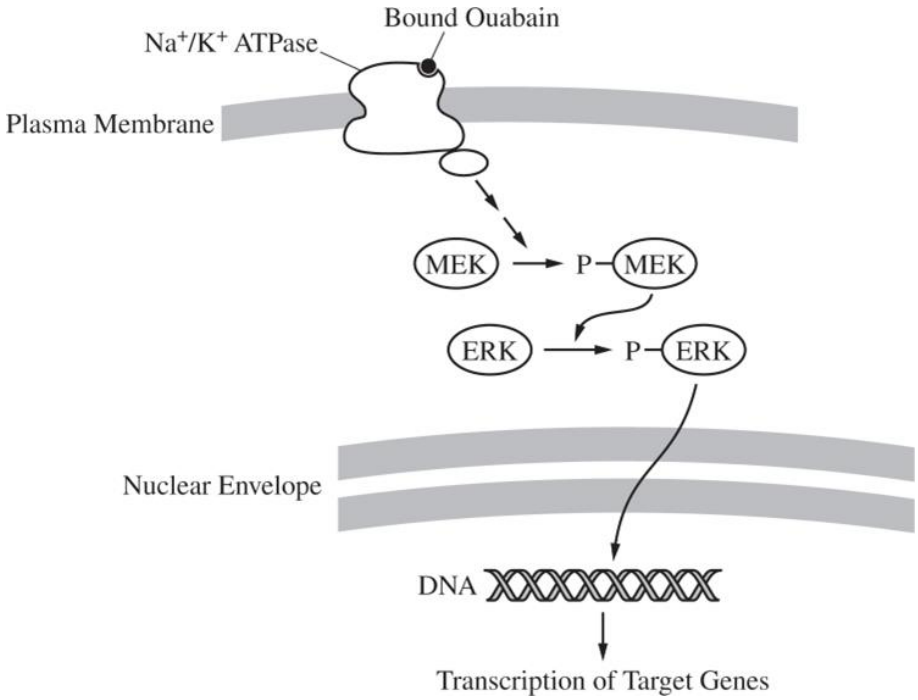

Figure 3. Signal transduction pathway hypothesized to play a role in the increased number of PKD cells

The scientists hypothesized that a signal transduction pathway that includes the protein kinases MEK and ERK (Figure 3) may play a role in PKD symptoms.

In a third experiment, the scientists added an inhibitor of phosphorylated MEK (pMEK) to the PKD cells exposed to 10^4 pM ouabain.

(d)

(i) Based on Figure 3, **predict** the change in the relative ratio of ERK to pERK in ouabain-treated PKD cells with the inhibitor compared with ouabain-treated PKD cells without the inhibitor. Provide reasoning to **justify** your prediction.

(ii) Using the data in Figure 1 AND the signal transduction pathway represented in Figure 3, **explain** how the concentration of cyclin proteins may increase in PKD cells treated with 10^4 pM ouabain.

Write your responses to this question only on the designated pages in the separate Free Response booklet.

© 2024 College Board.
Visit College Board on the web: collegeboard.org.

GO ON TO THE NEXT PAGE.

2. Geneticists investigated the mode of inheritance of a rare disorder that alters glucose metabolism and first shows symptoms in adulthood. The disorder alters glucose metabolism.

(a)

(i) **Describe** the atoms AND types of bonds in a glucose molecule.

TABLE 1. AVERAGE BLOOD GLUCOSE LEVELS OF INDIVIDUALS IN GENERATION IV

Individual	Average Blood Glucose Level (mg/dL ± $2SE_*$)
IV−1	170 ± 15
IV−2	190 ± 10
IV−3	145 ± 5
IV−4	165 ± 15
IV−5	110 ± 15
IV−6	125 ± 5
IV−7	105 ± 15
IV−8	120 ± 10

TABLE 2. PHENOTYPIC CLASSIFICATIONS BASED ON BLOOD GLUCOSE LEVELS

Phenotype	Blood Glucose Level (mg/dL)
Normal	< 140 mg/dL
At risk	140 − 199 mg/dL
Affected	≥ 200 mg/dL

(b)

(i) Using the template in the space provided for your response, **construct** an appropriately labeled graph based on the data in Table 1.

(ii) **Determine** one individual who is both at risk of developing the disorder and has a significantly different blood glucose level from that of individual IV−1.

© 2024 College Board.
Visit College Board on the web: collegeboard.org.

GO ON TO THE NEXT PAGE.

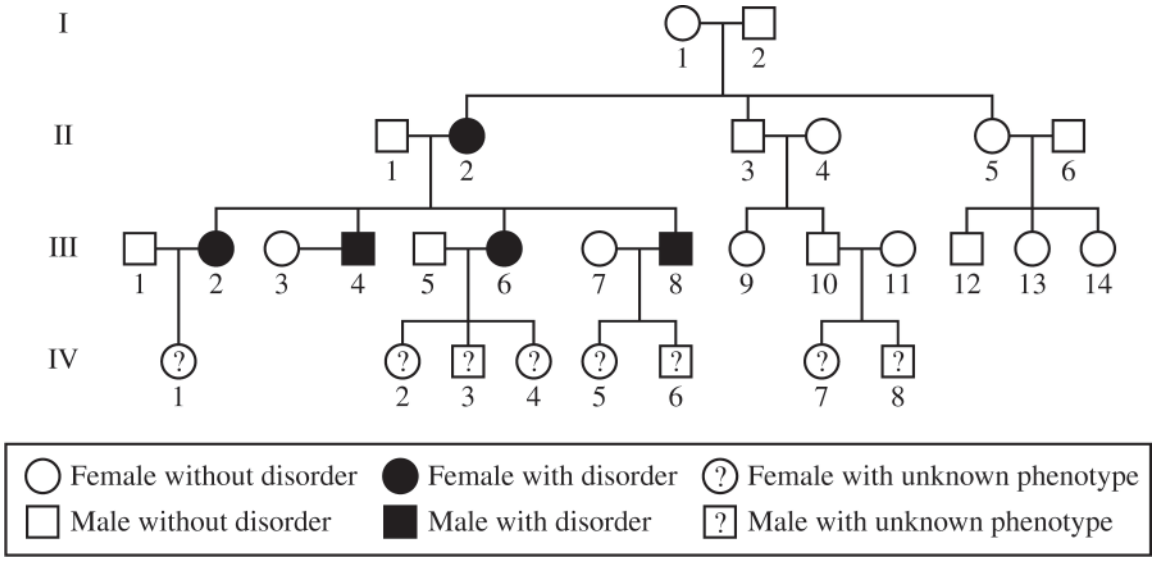

Figure 1. Pedigree of a family showing individuals with the glucose metabolism disorder. A question mark indicates that the phenotype is unknown.

(c)

The geneticists studied a family in which some individuals of generations II and III are known to have the disorder. Based on the pedigree (Figure 1), the geneticists concluded that the disorder arose in individual II−2 and was caused by a mutation in mitochondrial DNA.

(i) Based on the pedigree, **identify** all individuals in generation IV who can pass on the mutation to their children.

(d)

(i) Based on the fact that individual II−2 is affected, a student claims that the disorder is inherited in an X-linked recessive pattern.

(ii) Based on the student's claim, **predict** which individuals of generation III will be affected by the disorder.

(iii) Based on the pedigree, **justify** why the data do NOT support the student's claim.

Write your responses to this question only on the designated pages in the separate Free Response booklet.

© 2024 College Board.
Visit College Board on the web: collegeboard.org.

GO ON TO THE NEXT PAGE.

3. Researchers hypothesize that the plant compound resveratrol improves mitochondrial function. To test this hypothesis, researchers dissolve resveratrol in dimethyl sulfoxide (DMSO). The solution readily passes through cell membranes. They add the resveratrol solution to mammalian muscle cells growing in a nutrient-rich solution (culture medium) that contains glucose. They measure ATP production at several time points after the addition of the resveratrol solution and find an increase in ATP production by the muscle cells.

(a) **Describe** the primary advantage for a mammalian muscle cell in using aerobic respiration over fermentation.

(b) **Identify** an appropriate negative control for this experiment that would allow the researchers to conclude that ATP is produced in response to the resveratrol treatment.

(c) **Predict** the effect on short-term ATP production when resveratrol-treated mammalian muscle cells are grown in a culture medium that lacks glucose or other sugars.

(d) The researchers find that resveratrol stimulates the production of components of the electron transport chain. The researchers claim that treatment with resveratrol will also increase oxygen consumption by the cells if glucose is not limiting. **Justify** the claim.

Write your responses to this question only on the designated pages in the separate Free Response booklet.

© 2024 College Board.
Visit College Board on the web: collegeboard.org.

GO ON TO THE NEXT PAGE.

4. In 1981 a single immature male *Geospiza conirostris* finch flew more than 100 kilometers from the Galápagos island of Española to the Galápagos island of Daphne Major, where no *G. conirostris* finches were living. The immigrant finch bred with a female *G. fortis*, a species of finch common on Daphne Major. The F_1 finches and later generations interbred only within their lineage. By 2012 scientists counted 23 individuals, including eight breeding pairs, within this hybrid lineage on Daphne Major. The hybrid lineage became known as Big Bird.

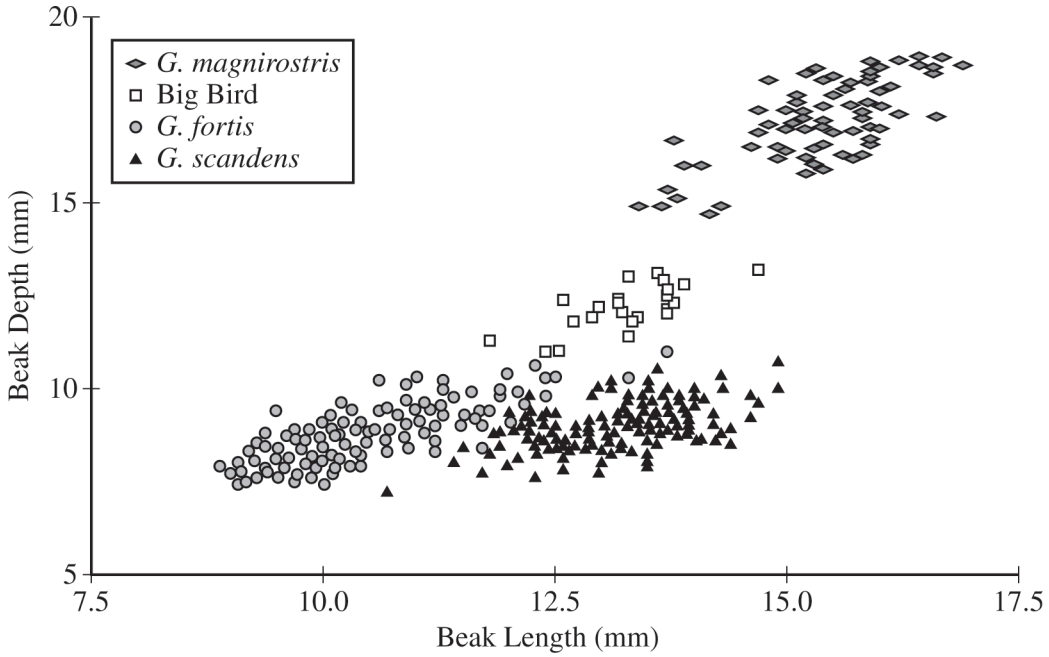

Birds with different beak shapes and sizes eat different types of food. The dimensions of the Big Bird beaks relative to the beaks of the major competitor finch species on Daphne Major are shown in Figure 1.

Figure 1. The dimensions of the beaks of the Big Bird lineage and of its major competitor species in 2012 on Daphne Major. Each symbol represents the beak dimensions of a single bird.

(a) The Big Bird lineage became reproductively isolated from *G. fortis*. **Describe** one prezygotic mechanism that likely contributed to the reproductive isolation of the Big Bird lineage from *G. fortis*.

(b) Based on the data in Figure 1, **explain** why the Big Bird population has been able to survive and reproduce on Daphne Major.

(c) A virus infects and kills all *G. magnirostris* on Daphne Major but does not affect the other finch species. Assuming food type and availability stay the same, **predict** the most likely change in the beak phenotype of the Big Bird population after six more generations.

(d) Provide reasoning to **justify** your prediction in part (c).

Write your responses to this question only on the designated pages in the separate Free Response booklet.

© 2024 College Board.
Visit College Board on the web: collegeboard.org.

GO ON TO THE NEXT PAGE.

5. Annual plants complete their life cycle, including germination, seed production, and death, within one year. *Ambrosia trifida* (giant ragweed) is an annual plant that readily colonizes any land that has had a disturbance such as plowing. The plant is considered an invasive species in regions outside of its native range. In a particular region, the seeds of *A. trifida* germinate from early March through the end of the summer, while the seeds of other annual plants require warmer soil temperatures and thus germinate from late April through the end of the summer.

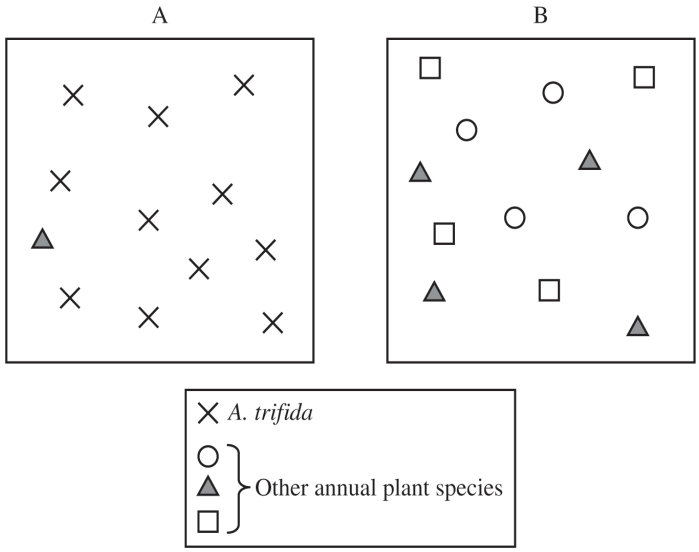

Researchers studied the influence of *A. trifida* on the biodiversity of other annual plant species that grow in the same field. In early spring, the researchers marked off identical plots of land in a field that had been plowed the previous fall and not replanted with new crops. All plants that grew on one half of the plots were left untouched (Figure 1A), while all germinating *A. trifida* seedlings were removed from the other half of the plots throughout the spring and summer (Figure 1B). In late summer, the researchers counted and identified all plants that grew in the plots. The distribution of plants is represented by the symbols in Figures 1A and 1B.

Figure 1. Representations of plant identity and distribution in experimental plots in late summer. Each box represents one typical experimental plot, and each symbol represents 10 individual plants.

(a) Describe a cause of logistic growth of the ragweed population.

(b) Based on the representation in Figure 1, **explain** why the scientists claim that plot B would be more resilient than plot A in response to a sudden environmental change.

In a third group of plots, the researchers removed all seedlings of all plants that germinated before June 1. All plants that germinated after June 1 were left untouched.

(c)

(i) Using the template in the space provided for your response and the symbols shown in Figure 1, **represent** the expected plant species that would be found in this third group of plots three months later. Draw no more than 12 symbols. Assume all other environmental conditions are the same as for the initial study described.

(d) **Explain** how an invasive species such as ragweed affects ecosystem biodiversity, as illustrated in Figure 1.

Write your responses to this question only on the designated pages in the separate Free Response booklet.

© 2024 College Board.
Visit College Board on the web: collegeboard.org.

GO ON TO THE NEXT PAGE.

6.

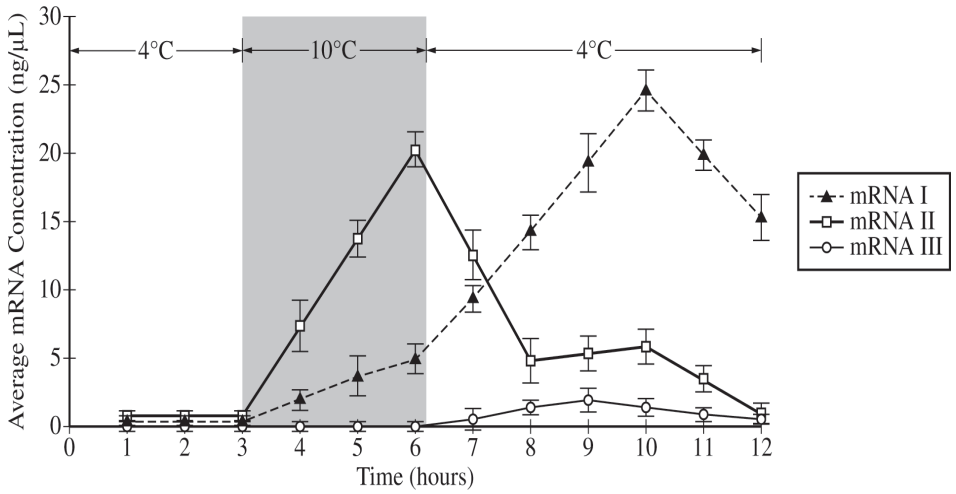

The small invertebrate krill species *Thysanoessa inermis* is adapted to cold (4°C) seawater. Over the past ten years, there has been a gradual increase in the water temperature of the krill's habitat. A sustained increase in water temperature may ultimately affect the ability of the krill to survive.

One effect of higher temperatures is protein misfolding within cells. Krill have several *hsp* genes that code for heat-shock proteins (HSPs). These proteins help prevent protein misfolding or help to refold proteins to their normal shapes.

Scientists conducted experiments on *T. inermis* to detect changes in the expression of *hsp* genes when the krill were exposed to temperatures above 4°C. An experimental group of krill was maintained in tanks with 4°C seawater and then placed into tanks with 10°C seawater for approximately three hours. The krill were then given a six-hour recovery period in the 4°C seawater tanks. A control group of krill was moved from a tank of 4°C seawater to another tank of 4°C seawater for approximately three hours and then returned to the original tank. The scientists analyzed *hsp* gene expression by measuring the concentrations of three mRNAs (I, II, III) transcribed from certain *hsp* genes in both the heat-shocked krill (Figure 1) and the control krill. For the control krill, no transcription of the *hsp* genes was detected throughout the test period (data not shown).

Figure 1. Average concentration of three mRNAs (I, II, III) transcribed from *hsp* genes in krill heat shocked at 10°C. Error bars represent $\pm 2SE_{\bar{x}}$.

(a) **Identify** the *hsp* mRNA that has the slowest rate of concentration increase in response to heat-shock treatment.

(b) **Describe** the trend in the average concentration of mRNA I throughout the experiment.

(c) The scientists hypothesized that the heat-shock protein (HSP) translated from mRNA I plays a greater role in refolding proteins than does the HSP translated from mRNA II. Use the data to **support** the hypothesis.

(d) mRNAs I and II are transcribed from the same gene. **Explain** how a cell can produce two different mRNAs from the same gene.

Write your responses to this question only on the designated pages in the separate Free Response booklet.

© 2024 College Board.
Visit College Board on the web: collegeboard.org.

GO ON TO THE NEXT PAGE.

STOP

END OF EXAM

© 2024 College Board.
Visit College Board on the web: collegeboard.org.

2022

AP® CollegeBoard

AP® Biology
Free-Response Questions

Note: This document shows the updated layout for the free-response questions in Section II and is meant for example purposes only. The updated layout will appear on the 2024 exam.

© 2024 College Board. College Board, Advanced Placement, AP, AP Central, and the acorn logo are registered trademarks of College Board. Visit College Board on the web: collegeboard.org.

AP Central is the official online home for the AP Program: apcentral.collegeboard.org.

AP® BIOLOGY EQUATIONS AND FORMULAS

Statistical Analysis and Probability

Mean

$$\bar{x} = \frac{1}{n}\sum_{i=1}^{n} x_i$$

Standard Deviation

$$s = \sqrt{\frac{\sum (x_i - \bar{x})^2}{n-1}}$$

Standard Error of the Mean

$$SE_{\bar{x}} = \frac{s}{\sqrt{n}}$$

Chi-Square

$$\chi^2 = \sum \frac{(o-e)^2}{e}$$

Chi-Square Table

p value	Degrees of Freedom							
	1	2	3	4	5	6	7	8
0.05	3.84	5.99	7.81	9.49	11.07	12.59	14.07	15.51
0.01	6.63	9.21	11.34	13.28	15.09	16.81	18.48	20.09

$\bar{x}$ = sample mean

n = sample size

s = sample standard deviation (i.e., the sample-based estimate of the standard deviation of the population)

o = observed results

e = expected results

Σ = sum of all

Degrees of freedom are equal to the number of distinct possible outcomes minus one.

Laws of Probability

If A and B are mutually exclusive, then:

$$P(\text{A or B}) = P(\text{A}) + P(\text{B})$$

If A and B are independent, then:

$$P(\text{A and B}) = P(\text{A}) \times P(\text{B})$$

Hardy-Weinberg Equations

$p^2 + 2pq + q^2 = 1$

$p + q = 1$

p = frequency of allele 1 in a population

q = frequency of allele 2 in a population

Metric Prefixes

Factor	Prefix	Symbol
10^9	giga	G
10^6	mega	M
10^3	kilo	k
10^{-1}	deci	d
10^{-2}	centi	c
10^{-3}	milli	m
10^{-6}	micro	μ
10^{-9}	nano	n
10^{-12}	pico	p

Mode = value that occurs most frequently in a data set

Median = middle value that separates the greater and lesser halves of a data set

Mean = sum of all data points divided by number of data points

Range = value obtained by subtracting the smallest observation (sample minimum) from the greatest (sample maximum)

Rate and Growth

Rate

$$\frac{dY}{dt}$$

dY = amount of change

dt = change in time

Population Growth

$$\frac{dN}{dt} = B - D$$

B = birth rate

D = death rate

N = population size

Exponential Growth

$$\frac{dN}{dt} = r_{max}N$$

K = carrying capacity

r_{max} = maximum per capita growth rate of population

Logistic Growth

$$\frac{dN}{dt} = r_{max}N\left(\frac{K-N}{K}\right)$$

Simpson's Diversity Index

$$\text{Diversity Index} = 1 - \Sigma\left(\frac{n}{N}\right)^2$$

n = total number of organisms of a particular species

N = total number of organisms of all species

Water Potential (Ψ)

$$\Psi = \Psi_P + \Psi_S$$

Ψ_P = pressure potential

Ψ_S = solute potential

The water potential will be equal to the solute potential of a solution in an open container because the pressure potential of the solution in an open container is zero.

The Solute Potential of a Solution

$$\Psi_S = -iCRT$$

i = ionization constant (1.0 for sucrose because sucrose does not ionize in water)

C = molar concentration

R = pressure constant (R = 0.0831 liter bars/mole K)

T = temperature in Kelvin (ºC + 273)

pH = $-\log[H^+]$

Surface Area and Volume

Surface Area of a Sphere

$$SA = 4\pi r^2$$

Surface Area of a Rectangular Solid

$$SA = 2lh + 2lw + 2wh$$

Surface Area of a Cylinder

$$SA = 2\pi rh + 2\pi r^2$$

Surface Area of a Cube

$$SA = 6s^2$$

Volume of a Sphere

$$V = \frac{4}{3}\pi r^3$$

Volume of a Rectangular Solid

$$V = lwh$$

Volume of a Cylinder

$$V = \pi r^2 h$$

Volume of a Cube

$$V = s^3$$

r = radius

l = length

h = height

w = width

s = length of one side of a cube

SA = surface area

V = volume

BIOLOGY

SECTION II

Time—1 hour and 30 minutes

6 Questions

Directions: Questions 1 and 2 are long free-response questions that require about 25 minutes each to answer. Questions 3 through 6 are short free-response questions that require about 10 minutes each to answer.

Read each question carefully and completely. Answers must be written out in paragraph form. Outlines, bulleted lists, or diagrams alone are not acceptable.

You may plan your answers in this orange booklet, but no credit will be given for anything written in this booklet. **You will only earn credit for what you write in the separate Free Response booklet.**

Question 1 is on the following page.

© 2024 College Board.
Visit College Board on the web: collegeboard.org.

GO ON TO THE NEXT PAGE.

1. Individuals infected with the bacterium *Vibrio cholerae* experience severe loss of water from the body (dehydration). This is due to the effects of the bacterial cholera toxin that enters intestinal cells.

(a)

(i) **Describe** one characteristic of a membrane that requires a channel be present for chloride ions to passively cross the membrane.

(ii) **Explain** why the movement of chloride ions out of intestinal cells leads to water loss.

Scientists studied the effects of cholera toxin on four samples of isolated intestinal cell membranes containing the G protein-related signal transduction components shown in Figure 1. GTP was added to samples II and IV only; cholera toxin was added to samples III and IV only. The scientists then measured the amount of cAMP produced by the adenylyl cyclase in each sample (Table 1).

TABLE 1. AMOUNT OF cAMP PRODUCED FROM INTESTINAL CELL MEMBRANES IN THE ABSENCE OR PRESENCE OF CHOLERA TOXIN

Sample	GTP	Cholera Toxin	Rate of cAMP Production (pmol per mg adenylyl cyclase per min)
I	−	−	0.5
II	+	−	10.0
III	−	+	0.5
IV	+	+	127.0

present, +; absent,

(b)

(i) **Identify** an independent variable in the experiment.

(ii) **Identify** a negative control in the experiment.

(iii) **Justify** why the scientists included Sample III as a control treatment in the experiment.

© 2024 College Board.
Visit College Board on the web: collegeboard.org.

GO ON TO THE NEXT PAGE.

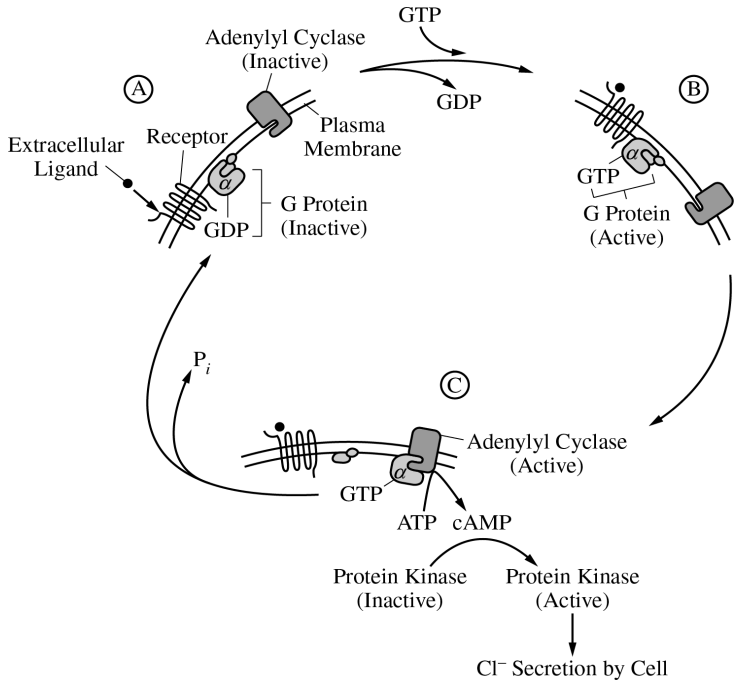

Figure 1. Under normal conditions, ligand binding to a G protein-coupled receptor results in chloride ion transport from an intestinal cell.

(c)

The binding of an extracellular ligand to a G protein-coupled receptor in the plasma membrane of a cell triggers intracellular signaling (Figure 1, A). After ligand binding, GTP replaces the GDP that is bound to Gsα, a subunit of the G protein (Figure 1, B). This causes Gsα to activate other cellular proteins, including adenylyl cyclase that converts ATP to cyclic AMP (cAMP). The cAMP activates protein kinases (Figure 1, C). In cells that line the small intestine, a cAMP-activated protein kinase causes further signaling that ultimately results in the secretion of chloride ions (Cl^-) from the cells. Under normal conditions, Gsα hydrolyzes GTP to GDP, thus inactivating adenylyl cyclase and stopping the signal (Figure 1, A).

(i) Based on the data, **describe** the effect of cholera toxin on the synthesis of cAMP.

(ii) **Calculate** the percent change in the rate of cAMP production due to the presence of cholera toxin in sample IV compared with sample II.

A drug is designed to bind to cholera toxin before it crosses the intestinal cell membrane. Scientists mix the drug with cholera toxin and then add this mixture and GTP to a sample of intestinal cell membranes.

(d)

(i) **Predict** the rate of cAMP production in pmol per mg adenylyl cyclase per min if the drug binds to all of the toxin. In a separate experiment, scientists engineer a mutant adenylyl cyclase that cannot be activated by Gsα.

(ii) The scientists claim that cholera toxin will not cause excessive water loss from whole intestinal cells that contain the mutant adenylyl cyclase. **Justify** this claim.

Write your responses to this question only on the designated pages in the separate Free Response booklet.

© 2024 College Board.
Visit College Board on the web: collegeboard.org.

GO ON TO THE NEXT PAGE.

2.

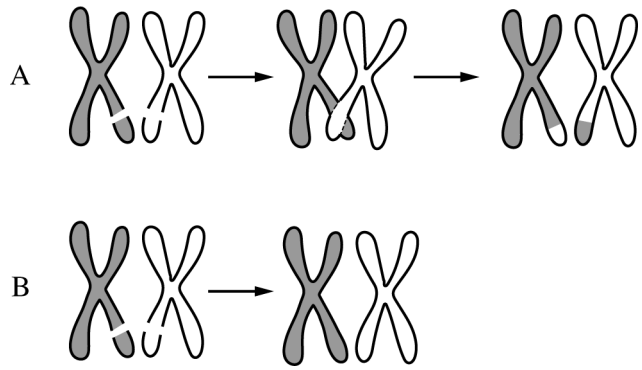

Figure 1. Double-strand breaks in chromatids are repaired with crossing over (A) or without crossing over (B).

During meiosis, double-strand breaks occur in chromatids. The double-strand breaks occur along the DNA backbone.

(a)

(i) **Describe** the process by which the double-stranded breaks occur.

The breaks are either repaired by the exchange of genetic material between homologous nonsister chromatids, which is the process known as crossing over (Figure 1A), or they are simply repaired without any crossing over (Figure 1B). Plant breeders developing new varieties of corn are interested in determining whether, in corn, a correlation exists between the number of meiotic double-strand chromatid breaks and the number of crossovers.

Using specialized staining and microscopy techniques, scientists counted the number of double-strand chromatid breaks and the number of crossovers in the same number of meiotic gamete-forming cells of six inbred strains of corn (Table 1).

TABLE 1. NUMBER OF CHROMATID DOUBLE-STRAND BREAKS AND AVERAGE NUMBER OF CROSSOVERS IN INBRED STRAINS OF CORN

Strain of Corn	Number of Double-Strand Breaks	Average Number of Crossovers (± $2SE_*$)
I	710	19.5 ± 0.5
II	650	18.0 ± 0.7
III	600	17.5 ± 1.0
IV	510	16.0 ± 1.0
V	425	14.0 ± 0.5
VI	325	11.0 ± 1.5

© 2024 College Board.
Visit College Board on the web: collegeboard.org.

GO ON TO THE NEXT PAGE.

(b)

(i) Using the template in the space provided for your response, **construct** an appropriately labeled graph that represents the data in Table 1 and allows examination of a possible correlation between double-strand breaks and crossovers.

(ii) Based on the data, **determine** whether corn strains I, II, and III differ in their average number of crossovers.

(c)

(i) Based on the data, **describe** the relationship between the average number of double-strand breaks and the average number of crossovers in the strains of corn analyzed in the experiment.

Crossing over (Figure 1A) creates physical connections that are required for proper separation of homologous chromosomes during meiosis. A diploid cell with four pairs of homologous chromosomes undergoes meiosis to produce four haploid cells. Crossing over occurs between only three of the pairs.

(d)

(i) **Predict** the number of chromosomes most likely present in each of the four haploid cells.

(ii) Provide reasoning to **justify** your prediction.

(iii) **Explain** how plant breeders can use the information in Table 1 to help develop new varieties of corn.

Write your responses to this question only on the designated pages in the separate Free Response booklet.

© 2024 College Board.
Visit College Board on the web: collegeboard.org.

GO ON TO THE NEXT PAGE.

3. Fireflies emit light when the enzyme luciferase catalyzes a reaction in which its substrate, D-luciferin, reacts to form oxyluciferin and other products (Figure 1). In order to determine the optimal temperature for this enzyme, scientists added ATP to a solution containing D-luciferin, luciferase, and other substances needed for the reaction. They then measured the amount of light emitted during the first three seconds of the reaction when it was carried out at different temperatures.

$$\text{D-Luciferin} + O_2 + \text{ATP} \xrightarrow{\text{Luciferase}} \text{Oxyluciferin} + CO_2 + \text{AMP} + PP_i + \text{Light}$$

Figure 1. Light is emitted as a result of the reaction catalyzed by luciferase.

(a) **Describe** a characteristic of the luciferase enzyme that allows it to catalyze the reaction.

(b) **Identify** the dependent variable in the experiment.

(c) **State** the null hypothesis for the experiment.

(d) A student claims that, as temperature increases, there will be an increase in the amount of light given off by the reaction in the first three seconds. **Support** the student's claim.

Write your responses to this question only on the designated pages in the separate Free Response booklet.

© 2024 College Board.
Visit College Board on the web: collegeboard.org.

GO ON TO THE NEXT PAGE.

4. Existing isolated brook trout populations in Newfoundland, Canada, were once part of a larger population that was fragmented at the end of the most recent glaciation period about 10,000 to 12,000 years ago. Researchers investigated 14 naturally separated stream populations of brook trout. They found that the populations are all genetically distinct and show differences in morphology.

   (a) **Describe** the prezygotic barrier that results in these genetically distinct populations.

   (b) Brook trout with longer fins are able to swim faster than brook trout with shorter fins. In one of the Newfoundland streams, the main prey of the brook trout evolved to move faster. For brook trout living in this stream, **explain** the difference in fitness between longer-finned individuals and shorter-finned individuals.

   (c) If two morphologically and behaviorally distinct populations of brook trout remain isolated for many generations, **predict** the likely impact on both populations.

   (d) Researchers claim that there are more genetic differences between any two current brook trout populations than there are between any single current population and the ancestral brook trout population from which all the trout are descended. Provide reasoning to **justify** their claim.

Write your responses to this question only on the designated pages in the separate Free Response booklet.

© 2024 College Board.
Visit College Board on the web: collegeboard.org.

GO ON TO THE NEXT PAGE.

5.

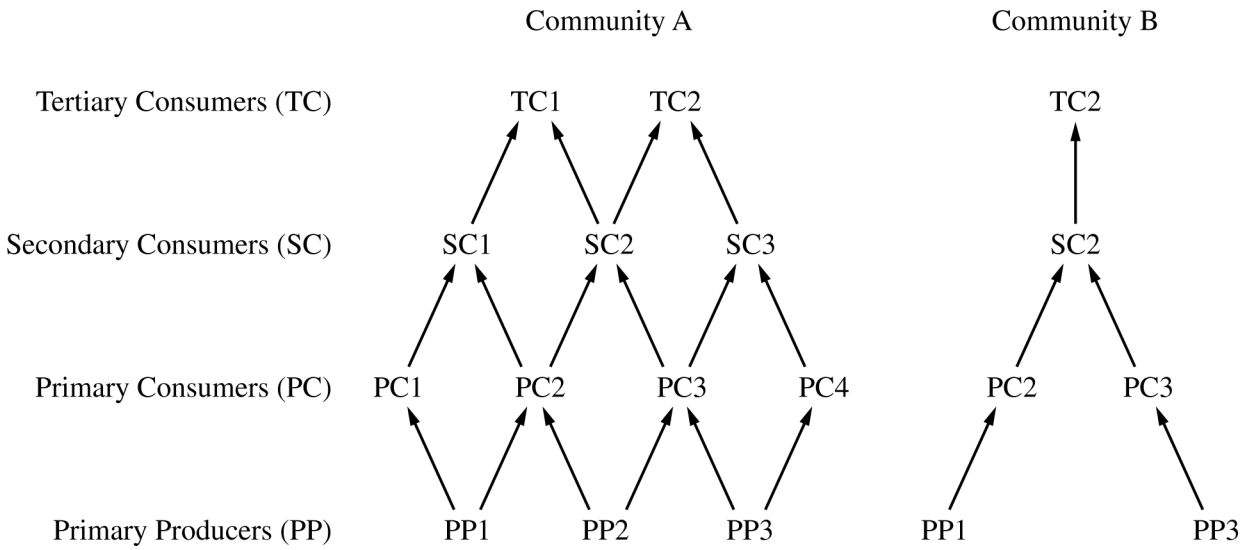

Figure 1. Models of two different communities with some of the same species

The following models represent all the interacting species in two different communities with some of the same species and feeding relationships. These models assume that both communities have the same initial biomass. The models can be used to understand the effects of human activities on the communities.

(a) **Describe** a characteristic of a community that makes a species invasive in that community but not invasive in a different community.

(b) **Explain** why removing species PP1 will have a greater effect on community B than on community A.

(c) An invasive species (INV) that eats individuals of species SC2 is introduced into community B. Using the template in the space provided for your response, for community B, indicate the feeding relationship for this invasive species by correctly placing **INV** to represent the invasive species and an **arrow** to represent the feeding relationship within community B.

(d) **Explain** how human activities that add toxins to the soil could change a community with many species at each trophic level, such as community A, into a community with few species at each trophic level, such as community B.

Write your responses to this question only on the designated pages in the separate Free Response booklet.

© 2024 College Board.
Visit College Board on the web: collegeboard.org.

GO ON TO THE NEXT PAGE.

6. Researchers are studying the use of RNA vaccines to protect individuals against certain diseases. To develop the vaccines, particular cells are first removed from an individual. Then mRNAs coding for specific proteins from a pathogen are introduced into the cells. The altered cells are injected back into the individual, where the cells make the proteins encoded by the introduced mRNAs. The individual then produces an immune response to the proteins that will help to protect the individual from developing a disease if exposed to the pathogen in the future.

When introduced into cells, the mRNAs used for vaccines must be stable so that they are not degraded before the encoded proteins are produced. Researchers developed several modified caps that they hypothesized might make the introduced mRNAs more stable than mRNAs with the normal GTP cap. To test the effect of the modified caps, the researchers produced mRNAs that differed only in their cap structure (no cap, the normal cap, or modified caps I, II, or III). They introduced the same amount of each mRNA to different groups of cells and measured the amount of time required for half of the mRNAs to degrade (mRNA half-life) and the total amount of protein translated from the mRNAs (Table 1).

TABLE 1. EFFECT OF mRNA CAP STRUCTURE ON mRNA HALF-LIFE AND PROTEIN TRANSLATED FROM THE INTRODUCED mRNA

5' Cap Structure	mRNA Half-Life ±2SE* (hours after introduction into cells)	Total Amount of Protein Translated from mRNA ±2SE* (relative to amount in normal cap)
No cap	1.41 ± 0.02	0.011 ± 0.000
Normal GTP cap	16.10 ± 1.83	1.000 ± 0.007
Modified cap I	15.50 ± 1.57	4.777 ± 0.042
Modified cap II	27.00 ± 2.85	13.094 ± 0.307
Modified cap III	18.09 ± 0.81	6.570 ± 0.075

(a) Based on the data, **identify** which cap structure is most likely to protect the end of the mRNAs from degradation.

(b) Based on the data for the mRNAs with modified caps, **describe** the relationship between the mRNA half-life and the total amount of protein produced.

(c) After examining the data on mRNA half-lives and the amount of protein produced, the researchers hypothesized that each mRNA molecule with modified cap I was translated more frequently than was each mRNA molecule with the normal GTP cap. **Evaluate** their hypothesis by comparing the data in Table 1.

(d) Introduction of mRNAs into cells allows the cells to produce foreign proteins that they might not normally produce. **Explain** why the production of a foreign protein may be more likely from the introduction of mRNA than DNA into cells.

Write your responses to this question only on the designated pages in the separate Free Response booklet.

© 2024 College Board.
Visit College Board on the web: collegeboard.org.

GO ON TO THE NEXT PAGE.

STOP

END OF EXAM

© 2024 College Board.
Visit College Board on the web: collegeboard.org.

2023

AP® Biology

Free-Response Questions

Note: This document shows the updated layout for the free-response questions in Section II and is meant for example purposes only. The updated layout will appear on the 2024 exam.

© 2023 College Board. College Board, Advanced Placement, AP, AP Central, and the acorn logo are registered trademarks of College Board.
Visit College Board on the web: collegeboard.org.

AP Central is the official online home for the AP Program: apcentral.collegeboard.org.

AP® BIOLOGY EQUATIONS AND FORMULAS

Statistical Analysis and Probability

Mean

$$\bar{x} = \frac{1}{n}\sum_{i=1}^{n} x_i$$

Standard Deviation

$$s = \sqrt{\frac{\sum (x_i - \bar{x})^2}{n - 1}}$$

Standard Error of the Mean

$$SE_{\bar{x}} = \frac{s}{\sqrt{n}}$$

Chi-Square

$$\chi^2 = \sum \frac{(o - e)^2}{e}$$

$\bar{x}$ = sample mean

n = sample size

s = sample standard deviation (i.e., the sample-based estimate of the standard deviation of the population)

o = observed results

e = expected results

Σ = sum of all

Degrees of freedom are equal to the number of distinct possible outcomes minus one.

Chi-Square Table

p value	Degrees of Freedom							
	1	2	3	4	5	6	7	8
0.05	3.84	5.99	7.81	9.49	11.07	12.59	14.07	15.51
0.01	6.63	9.21	11.34	13.28	15.09	16.81	18.48	20.09

Laws of Probability

If A and B are mutually exclusive, then:

$$P(\text{A or B}) = P(\text{A}) + P(\text{B})$$

If A and B are independent, then:

$$P(\text{A and B}) = P(\text{A}) \times P(\text{B})$$

Hardy-Weinberg Equations

$p^2 + 2pq + q^2 = 1$

$p + q = 1$

p = frequency of allele 1 in a population

q = frequency of allele 2 in a population

Metric Prefixes

Factor	Prefix	Symbol
10^9	giga	G
10^6	mega	M
10^3	kilo	k
10^{-1}	deci	d
10^{-2}	centi	c
10^{-3}	milli	m
10^{-6}	micro	μ
10^{-9}	nano	n
10^{-12}	pico	p

Mode = value that occurs most frequently in a data set

Median = middle value that separates the greater and lesser halves of a data set

Mean = sum of all data points divided by number of data points

Range = value obtained by subtracting the smallest observation (sample minimum) from the greatest (sample maximum)

Rate and Growth

Rate

$$\frac{dY}{dt}$$

dY = amount of change

dt = change in time

Population Growth

$$\frac{dN}{dt} = B - D$$

B = birth rate

D = death rate

N = population size

Exponential Growth

$$\frac{dN}{dt} = r_{\max} N$$

K = carrying capacity

$r_{\max}$ = maximum per capita growth rate of population

Logistic Growth

$$\frac{dN}{dt} = r_{\max} N \left(\frac{K - N}{K} \right)$$

Simpson's Diversity Index

$$\text{Diversity Index} = 1 - \Sigma \left(\frac{n}{N} \right)^2$$

n = total number of organisms of a particular species

N = total number of organisms of all species

Water Potential (Ψ)

$\Psi = \Psi_P + \Psi_S$

Ψ_P = pressure potential

Ψ_S = solute potential

The water potential will be equal to the solute potential of a solution in an open container because the pressure potential of the solution in an open container is zero.

The Solute Potential of a Solution

$\Psi_S = -iCRT$

i = ionization constant (1.0 for sucrose because sucrose does not ionize in water)

C = molar concentration

R = pressure constant (R = 0.0831 liter bars/mole K)

T = temperature in Kelvin (ºC + 273)

pH = $-\log[H^+]$

Surface Area and Volume

Surface Area of a Sphere

$SA = 4\pi r^2$

Surface Area of a Rectangular Solid

$SA = 2lh + 2lw + 2wh$

Surface Area of a Cylinder

$SA = 2\pi rh + 2\pi r^2$

Surface Area of a Cube

$SA = 6s^2$

Volume of a Sphere

$V = \frac{4}{3}\pi r^3$

Volume of a Rectangular Solid

$V = lwh$

Volume of a Cylinder

$V = \pi r^2 h$

Volume of a Cube

$V = s^3$

r = radius

l = length 3

h = height

w = width

s = length of one side of a cube

SA = surface area

V = volume

BIOLOGY

SECTION II

Time—1 hour and 30 minutes

6 Questions

Directions: Questions 1 and 2 are long free-response questions that require about 25 minutes each to answer. Questions 3 through 6 are short free-response questions that require about 10 minutes each to answer.

Read each question carefully and completely. Answers must be written out in paragraph form. Outlines, bulleted lists, or diagrams alone are not acceptable.

You may plan your answers in this orange booklet, but no credit will be given for anything written in this booklet. **You will only earn credit for what you write in the separate Free Response booklet.**

Question 1 is on the following page.

© 2023 College Board.
Visit College Board on the web: collegeboard.org.

GO ON TO THE NEXT PAGE.

1.

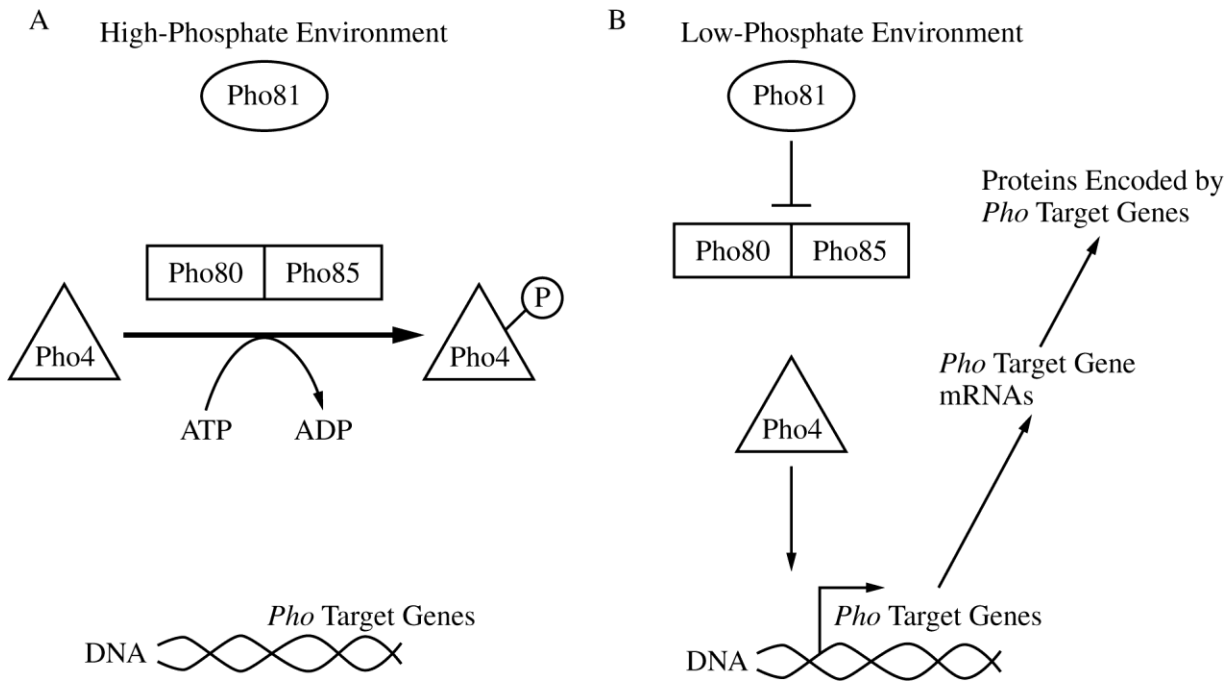

In eukaryotic microorganisms, the PHO signaling pathway regulates the expression of certain genes. These genes, *Pho* target genes, encode proteins involved in regulating phosphate homeostasis.

(a)

(i) **Describe** the effect that the addition of a charged phosphate group can have on a protein that would cause the protein to become inactive.

(ii) **Explain** how a signal can be amplified during signal transduction in a pathway such as the PHO signaling pathway.

When the level of extracellular inorganic phosphate (Pi) is high, a transcriptional activator Pho4 is phosphorylated by a complex of two proteins, Pho80–Pho85. As a result, the *Pho* target genes are not expressed. When the level of extracellular Pi is low, the activity of the Pho80–Pho85 complex is inhibited by another protein, Pho81, enabling Pho4 to induce the expression of these target genes. A simplified model of this pathway is shown in Figure 1.

Figure 1. A simplified model of the regulation of expression of *Pho* target genes in (A) a high-phosphate (high-Pi) environment and (B) a low-phosphate (low-Pi) environment

To study the role of the different proteins in the PHO pathway, researchers used a wild-type strain of yeast to create a strain with a mutant form of Pho81 (*pho81mt*) and a strain with a mutant form of Pho4 (*pho4mt*). In each of these mutant strains, researchers measured the activity of a particular enzyme, APase, which removes phosphates from its substrates and is encoded by *PHO1*, a *Pho* target gene (Table 1). They then determined the level of *PHO1* mRNA relative to that of the wild-type yeast strain, which was set to 10.

© 2023 College Board.
Visit College Board on the web: collegeboard.org.

GO ON TO THE NEXT PAGE.

TABLE 1. APase ACTIVITY AND RELATIVE AMOUNTS OF *PHO1* mRNA IN WILD-TYPE AND MUTANT STRAINS OF YEAST IN HIGH- AND LOW-PHOSPHATE ENVIRONMENTS

Yeast Strain	Mutation	APase Activity in High-Pi Environment (mU/mL/OD_{600}) $\pm 2SE_{\bar{x}}$	APase Activity in Low-Pi Environment (mU/mL/OD_{600}) $\pm 2SE_{\bar{x}}$	Relative Amounts of *PHO1* mRNA in High-Pi Environment $\pm 2SE_{\bar{x}}$	Relative Amounts of *PHO1* mRNA in Low-Pi Environment $\pm 2SE_{\bar{x}}$
Wild-type	None	0.5 ± 0.1	17.3 ± 0.9	0.1 ± 0.0	10 ± 2.0
pho81mt	Nonfunctional Pho81	0.4 ± 0.1	0.6 ± 0.1	0.7 ± 0.2	0.9 ± 0.8
pho4mt	Nonfunctional Pho4	0.5 ± 0.0	0.8 ± 0.2	0.6 ± 0.4	0.3 ± 0.1

(b)

(i) Based on Table 1, **identify** a dependent variable in the researchers' experiment.

(ii) **Justify** the researchers' using the wild-type strain for the creation of the mutant strains.

(iii) **Justify** the researchers' using mutant strains in which only a single component of the pathway was mutated in each strain.

(c)

(i) Based on the data in Table 1, **identify** the yeast strain and growth conditions that lead to the highest relative amount of *PHO1* mRNA.

(ii) **Calculate** the percent change in APase activity in wild-type yeast cells in a high-Pi environment compared with that of wild-type cells in a low-Pi environment.

In a follow-up experiment, researchers created a strain of yeast with a mutation that resulted in a nonfunctional Pho85 protein.

(d)

(i) Based on Figure 1, **predict** the effects of this mutation on *PHO1* expression in the mutant strain in a high-Pi environment.

(ii) Provide reasoning to **justify** your prediction.

Write your responses to this question only on the designated pages in the separate Free Response booklet.

© 2023 College Board.
Visit College Board on the web: collegeboard.org.

GO ON TO THE NEXT PAGE.

2. Elevated levels of CO_2 increase the rate of photosynthesis and growth in plants. Scientists studying the mechanisms involved in these increases examined a variety of species and found that when plants are exposed to elevated levels of CO_2, there is an increase in the number of chloroplasts per cell. To investigate whether the elevated levels of CO_2 have a similar effect on the number of mitochondria in plant cells, the scientists conducted a second experiment. then selected six of these species to quantify the number of mitochondria per cell when the plants were exposed to both normal and elevated levels of CO_2 (Table 1).

(a) **Describe** the role of the inner mitochondrial membrane in cellular respiration.

The scientists selected six of these species to quantify the number of mitochondria per cell when the plants were exposed to both normal and elevated levels of CO_2 (Table 1).

TABLE 1. AVERAGE NUMBER OF MITOCHONDRIA IN PLANTS EXPOSED TO NORMAL AND ELEVATED LEVELS OF CO_2

Species	Mitochondria at Normal CO_2 (per 100 μm^2 of cell area) $\pm 2SE_{\bar{x}}$	Mitochondria at Elevated CO_2 (per 100 μm^2 of cell area) $\pm 2SE_{\bar{x}}$
1	1.0 ± 0.10	1.6 ± 0.10
2	0.4 ± 0.05	0.9 ± 0.08
3	0.5 ± 0.07	0.9 ± 0.10
4	0.3 ± 0.03	0.6 ± 0.06
5	0.7 ± 0.06	1.5 ± 0.22
6	1.3 ± 0.15	2.4 ± 0.22

(b)

(i) Using the template in the space provided for your response, **construct** an appropriately labeled graph that represents the data in Table 1.

(ii) **Determine** which species show(s) a difference in the number of mitochondria between normal and elevated levels of CO_2.

© 2023 College Board.
Visit College Board on the web: collegeboard.org.

GO ON TO THE NEXT PAGE.

(c) Based on the data in Table 1, **describe** the relationship between the level of CO_2 and the average number of mitochondria per unit area of a cell.

The leaves of a particular plant species are typically green, but scientists notice a plant in which the leaves have white stripes. They determine that the stripes result from a mutation in mitochondrial DNA that interferes with the development of chloroplasts. The scientists crossed plants using pollen from the plant with white-striped leaves and ovules from a plant with green leaves.

(d)

(i) **Predict** the phenotype(s) of the leaves of offspring produced from this cross. Provide reasoning to **justify** your prediction.

(ii) **Explain** why plants with the same genotype are able to differ in the structure and/or number of certain organelles in response to changes in atmospheric levels of CO_2.

Write your responses to this question only on the designated pages in the separate Free Response booklet.

© 2023 College Board.
Visit College Board on the web: collegeboard.org.

GO ON TO THE NEXT PAGE.

3. Sand lances of the genus *Ammodytes* are small fish that function as keystone organisms in several coastal ecosystems. These sand lances are prey fish that support organisms at higher trophic levels. Scientists performed experiments to examine how sand lance populations are likely to be affected by the rising temperatures and CO_2 levels associated with climate change.

   Sand lance embryos typically develop and mature into adult fish at low temperatures (approximately 5°C) and stable, low CO_2 levels (approximately 400 μatm). Over the course of two years, the scientists measured the survival rate of sand lance embryos allowed to develop and mature in a laboratory at three different temperatures, 5°C, 7°C, and 10°C, with the level of CO_2 maintained at 400 μatm, 1,000 μatm, and 2,100 μatm for each temperature.

   (a) **Describe** the effect of increased biodiversity on the resilience of an ecosystem in a changing environment.

   (b) **Justify** the scientists' selecting 5°C as the lowest temperature and 400 μatm as the lowest CO_2 level in their study of sand lance embryo survival.

   (c) **State** a null hypothesis for the experiment.

   (d) The scientists claim that a reduction in the population size of the *Ammodytes* sand lances will affect the stability of the entire coastal ecosystem. Provide reasoning to **support** the scientists' claim.

Write your responses to this question only on the designated pages in the separate Free Response booklet.

© 2023 College Board.
Visit College Board on the web: collegeboard.org.

GO ON TO THE NEXT PAGE.

4.

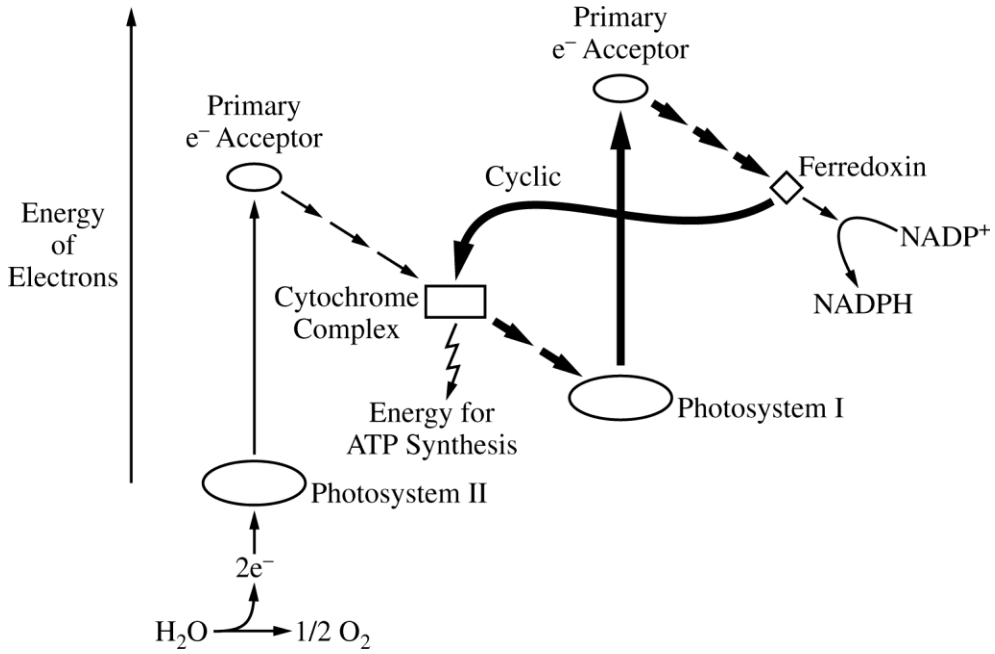

Noncyclic electron flow and cyclic electron flow are two major pathways of the light-dependent reactions of photosynthesis.

(a) **Describe** the role of chlorophyll in the photosystems of plant cells.

In noncyclic electron flow, electrons pass through photosystem II, then components of a chloroplast electron transport chain, and then photosystem I before finally reducing $NADP^+$ to NADPH. In cyclic electron flow, electrons cycle through photosystem I and some components of the electron transport chain (Figure 1).

Figure 1. The pathways of noncyclic and cyclic (heavy arrows) electron flow. The cytochrome complex is a component of the electron transport chain between the two photosystems.

(b) Based on Figure 1, **explain** why an increase in the ratio of NADPH to $NADP^+$ will cause an increase in the flow of electrons through the cyclic pathway.

(c) Using rice plants, scientists examined the effect of a mutation that results in the loss of the protein CRR6. CRR6 is a part of the photosystem I complex, and its absence reduces the activity of photosystem I. **Predict** the effect of the mutation on the rate of biomass (dry weight) accumulation.

(d) **Justify** your prediction in part (c).

Write your responses to this question only on the designated pages in the separate Free Response booklet.

© 2023 College Board.
Visit College Board on the web: collegeboard.org.

GO ON TO THE NEXT PAGE.

5. Ruminants are hoofed animals, including cattle and sheep, that have a unique four-chambered stomach specialized to digest tough, fiber-filled grasses. Researchers studying ruminants are investigating the morphological and molecular characteristics of different ruminant families in order to determine the evolutionary relationships among the families.

(a) **Describe** how a scientist would use a comparison of the DNA sequences of different organisms to suggest the most likely evolutionary relationship among the organisms.

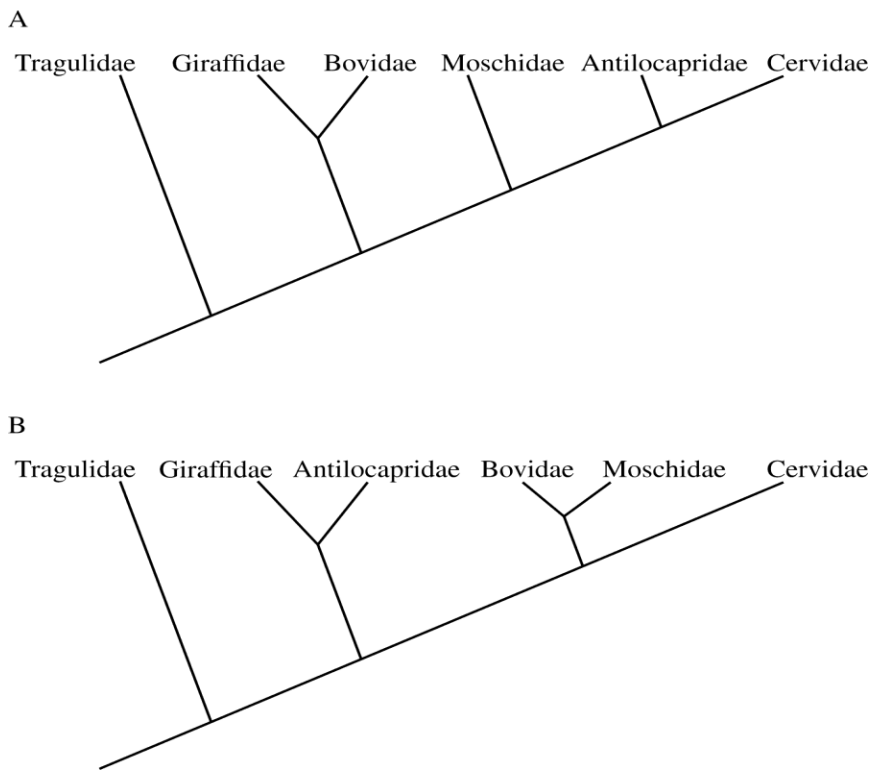

Figure 1. Cladogram of six ruminant families based on (A) morphological data and (B) molecular data

Cladograms of several ruminant families were constructed based on morphological data (Figure 1A) and molecular data (Figure 1B).

(b) Based on Figure 1, **explain** why Bovidae is likely to be more closely related to Moschidae than it is to Giraffidae.

© 2023 College Board.
Visit College Board on the web: collegeboard.org.

GO ON TO THE NEXT PAGE.

Table 1 shows a sample of the morphological characteristics present in each family used to construct the cladogram in Figure 1A.

TABLE 1. MORPHOLOGICAL CHARACTERISTICS FOUND IN EACH RUMINANT FAMILY

Characteristic Number	Morphological Characteristic	Tragulidae	Giraffidae	Bovidae	Moschidae	Antilocapridae	Cervidae
1	Extra tooth material			X		X	
2	Third stomach		X	X	X	X	X
3	Double opening for tear ducts					X	X

(c) Using the template in the space provided for your response, **represent** the point(s) at which characteristic 1, listed in Table 1, evolved by marking "X" on the line(s) of the cladogram in the correct location(s).

(d) Based on Figure 1A, **explain** why a characteristic found only in the Cervidae and Bovidae families is more likely evidence of convergent evolution than it is of common ancestry.

Write your responses to this question only on the designated pages in the separate Free Response booklet.

© 2023 College Board.
Visit College Board on the web: collegeboard.org.

GO ON TO THE NEXT PAGE.

6. Housekeeping genes encode proteins involved in universally important processes such as transcription, translation, and glycolysis. Because these genes appear to be expressed in all cells at constant levels, the expression of housekeeping genes is often used as a control when comparing how the expression of other genes varies under different conditions.

   Researchers studying the effect of pesticides on declining bee populations wanted to determine whether the expression of four housekeeping genes (*GAPDH*, *RPL32*, *RPS5*, and *TBP-AF*) was in fact constant in bees across different variables. The researchers collected samples of mRNA for each of the four genes and compared how their expression varied across the developmental stage of the bee, the sex of the bee, and the cell type from which the sample was taken. The mRNA from the samples was reverse transcribed to produce DNA copies of each gene. PCR was then used to amplify the DNA, and the Cq value was determined. The Cq value is the number of PCR cycles needed to produce a specified number of DNA copies. A high Cq value for a sample indicates the gene was expressed at a low level.

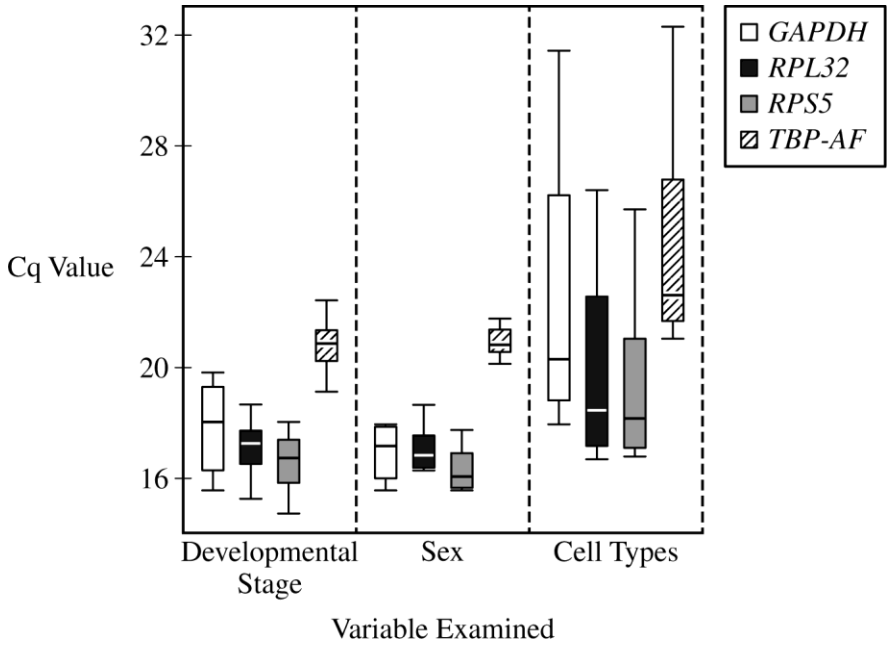

Figure 1. The effect of developmental stage, sex, and cell type on the Cq value of four housekeeping genes

   To analyze whether any of the examined variables affected expression of the housekeeping genes, researchers examined the range of Cq values for each gene in response to each variable. Genes with a wide range of Cq values were determined to be affected by the variable, while genes with a narrow range of Cq values were determined to be unaffected by the variable.

© 2023 College Board.
Visit College Board on the web: collegeboard.org.

GO ON TO THE NEXT PAGE.

(a) Based on the data in Figure 1, **identify** the gene that had the lowest median Cq value when bees of different developmental stages were compared.

(b) The Cq value is inversely proportional to the amount of mRNA from that gene in the starting sample. Based on the data in Figure 1, **identify** the gene that has the lowest level of gene expression regardless of variable.

(c) The scientists investigated the effect of pesticides on the expression of other genes in one cell type of a group of bees containing males and females of the same developmental stage. They hypothesized that *TBP-AF* would serve as the best control gene for this experiment. Use the data to **evaluate** their hypothesis.

(d) **Explain** how expression of a gene such as *GAPDH* can vary from one cell type to another within the same bee.

Write your responses to this question only on the designated pages in the separate Free Response booklet.

© 2023 College Board.
Visit College Board on the web: collegeboard.org.

GO ON TO THE NEXT PAGE.

STOP

END OF EXAM

© 2023 College Board.
Visit College Board on the web: collegeboard.org.